Nume: _____

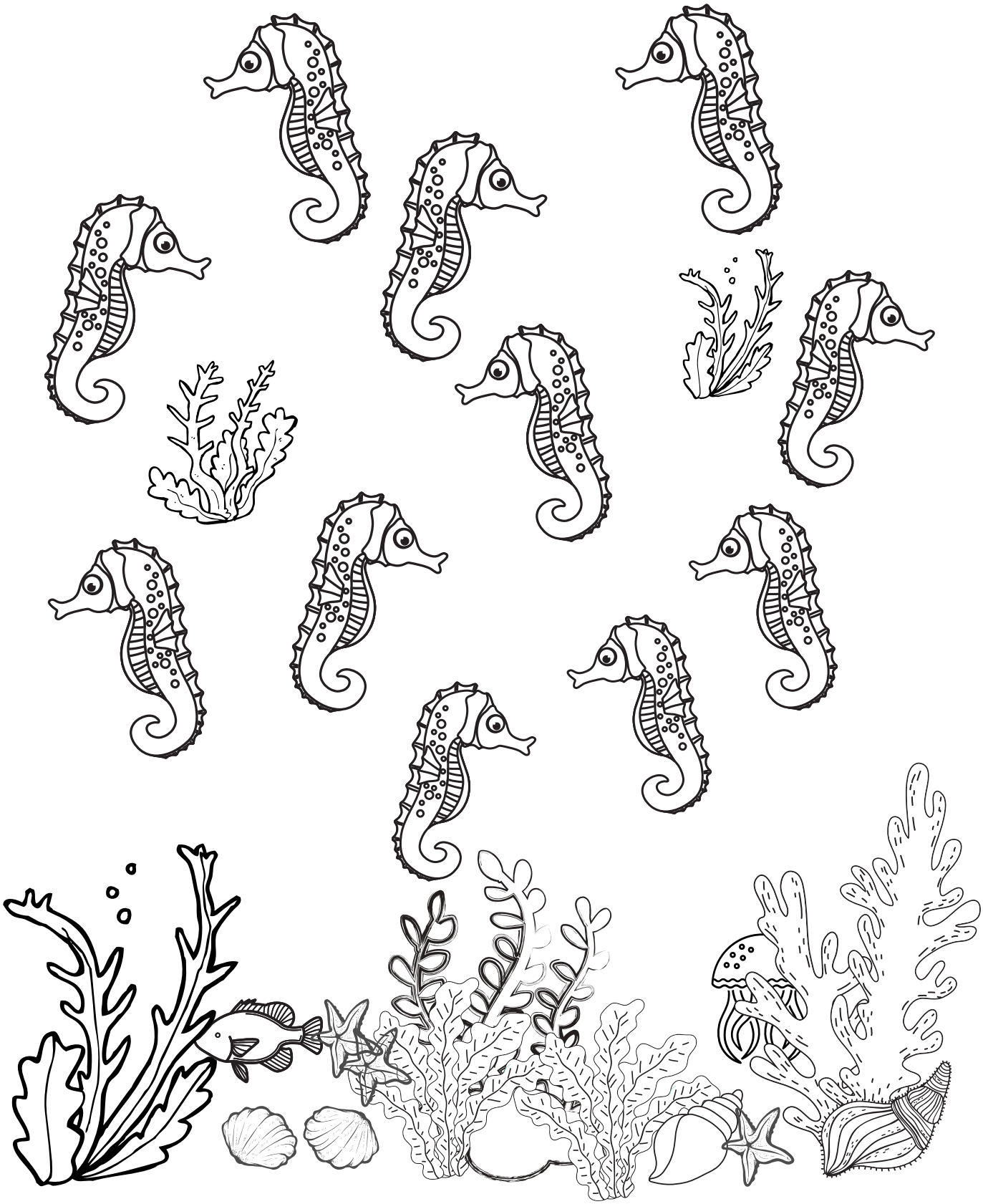

Scrie numărul căluților de mare care înoată spre stânga și numărul căluților de mare care înoată spre dreapta.

⇦ ☐ stânga

⇨ ☐ dreapta

Nume: _____

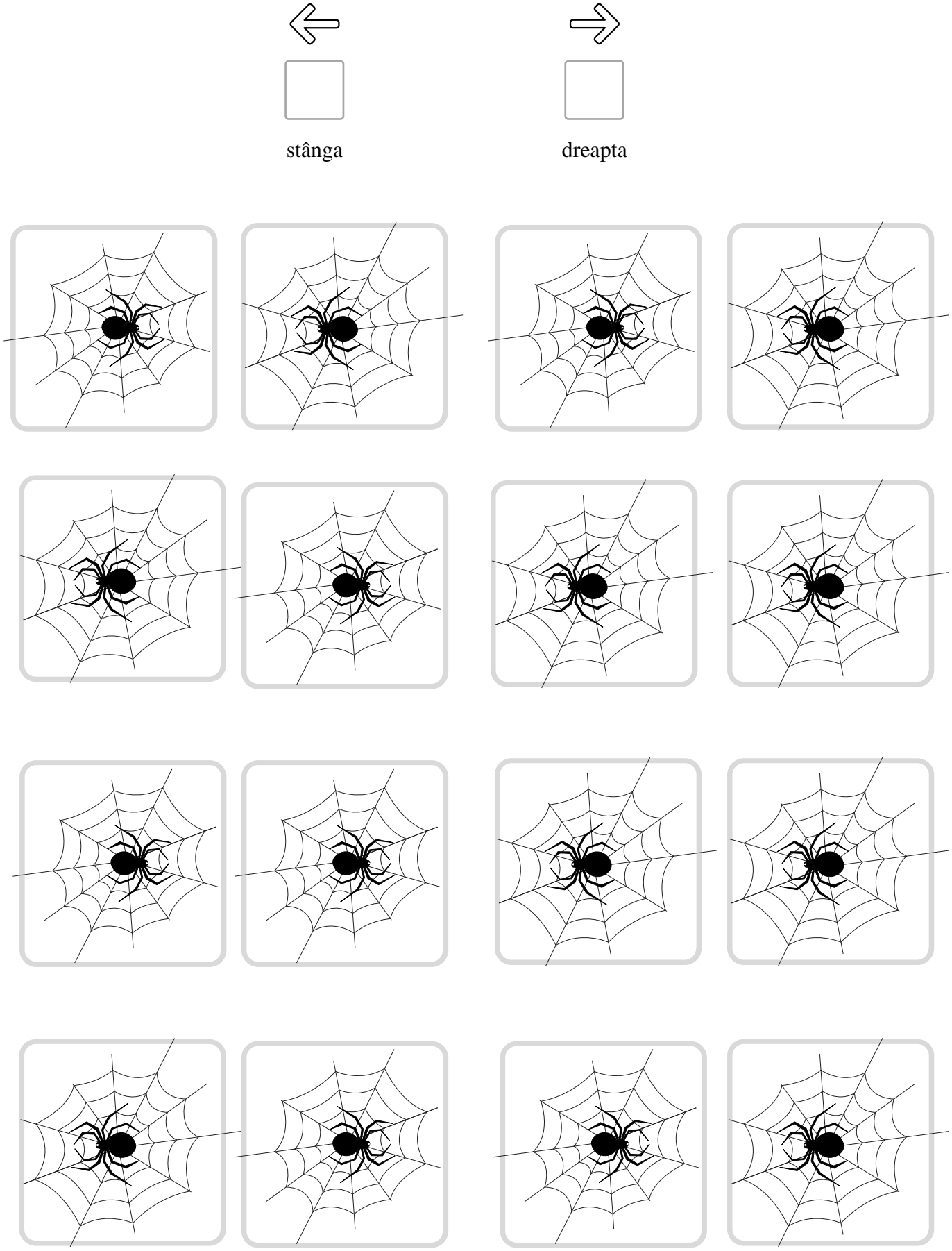

Scrie numărul păianjenilor care își țes pânza spre stânga și numărul păianjenilor care își țes pânza spre dreapta.

Nume: _____

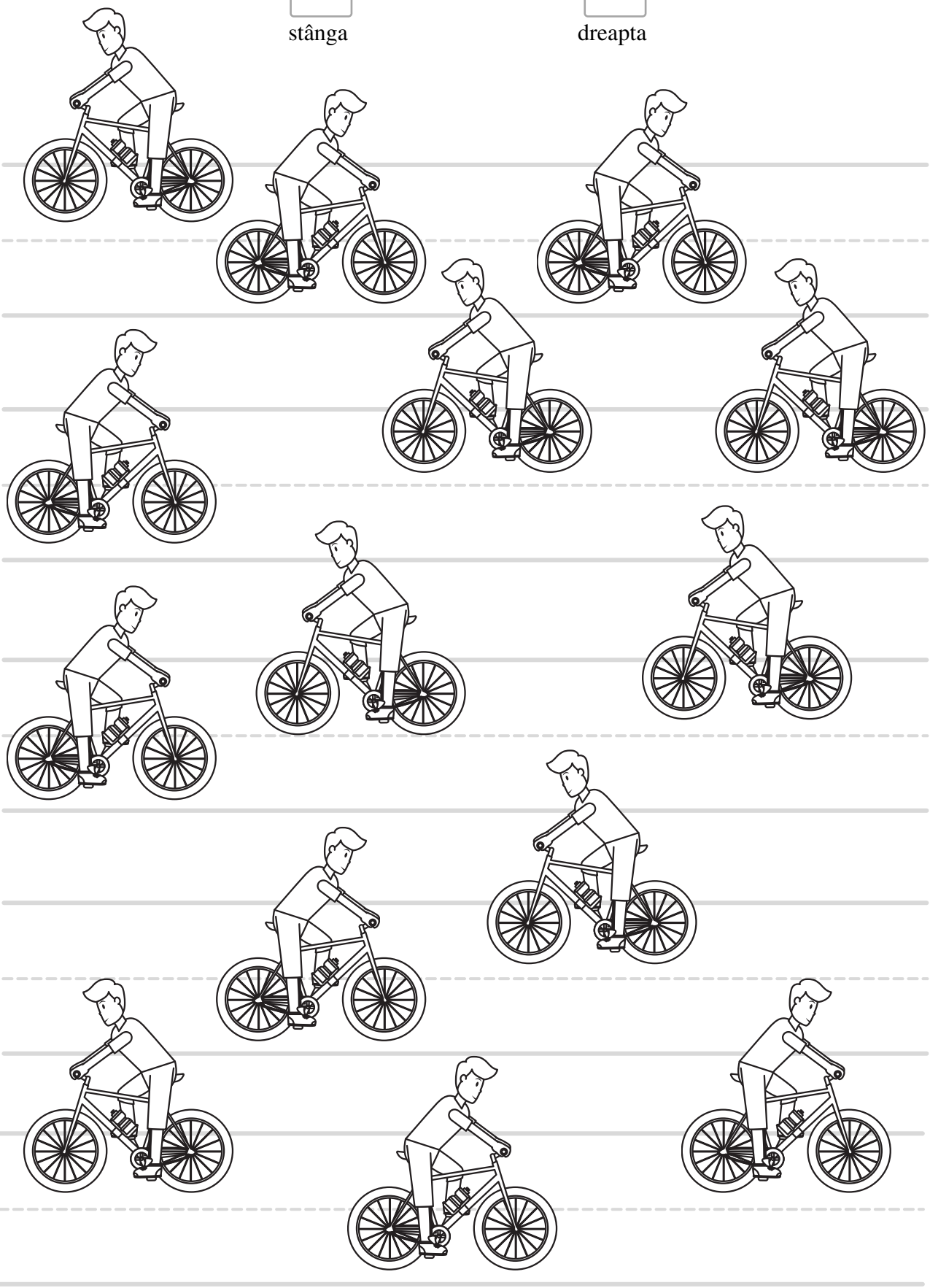

Scrie numărul bicicliștilor care pedalează spre stânga și numărul bicicliștilor care pedalează spre dreapta.

stânga

dreapta

Nume: _____

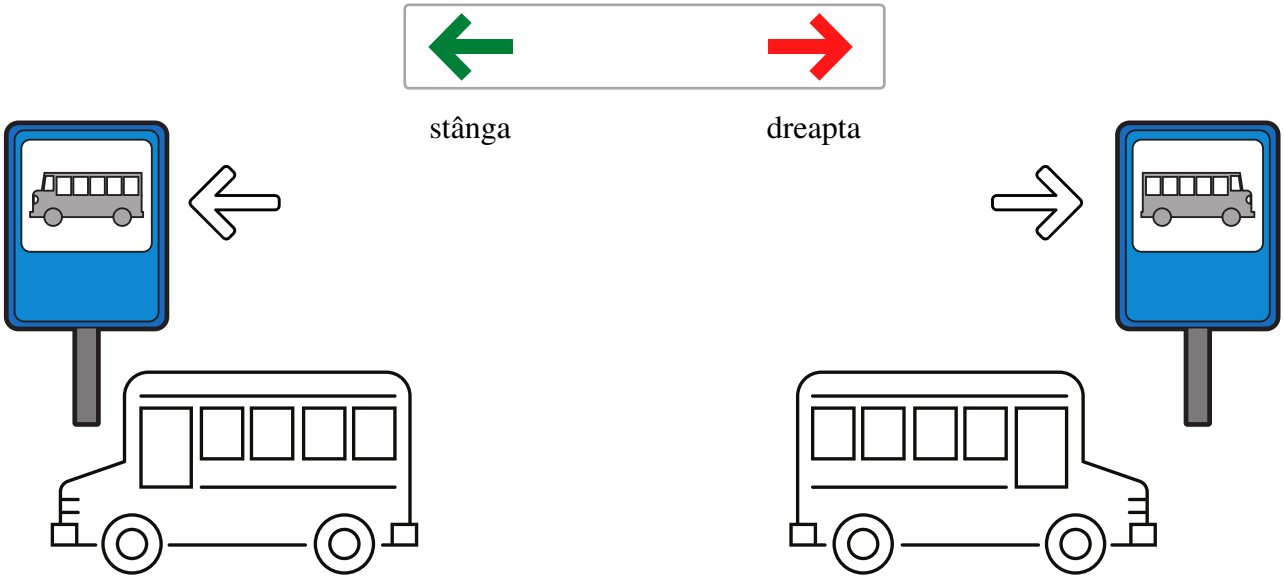

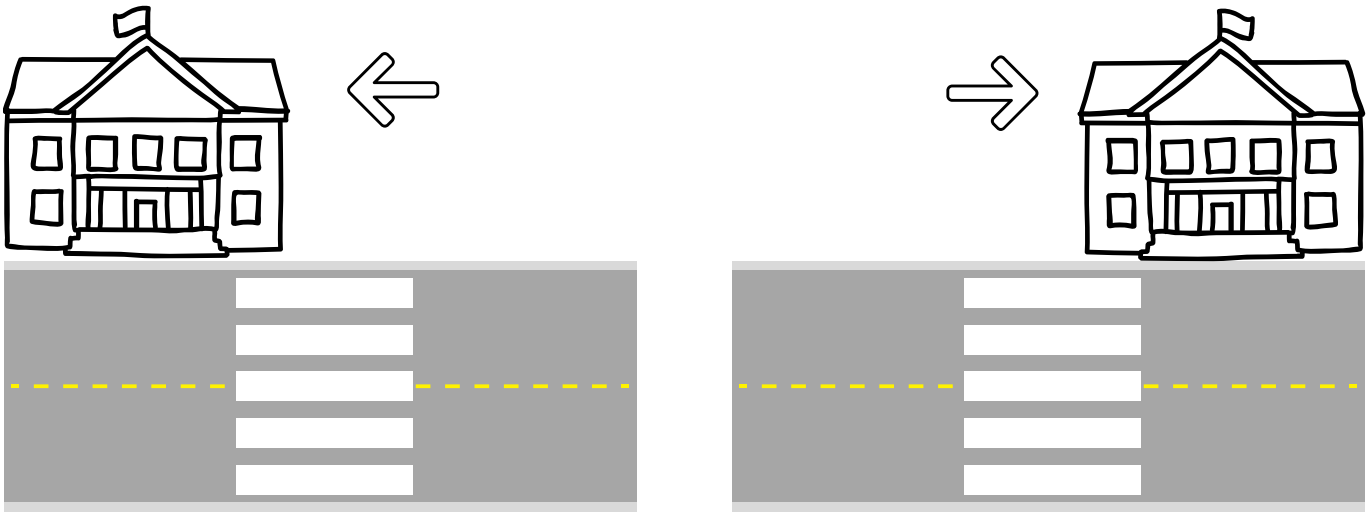

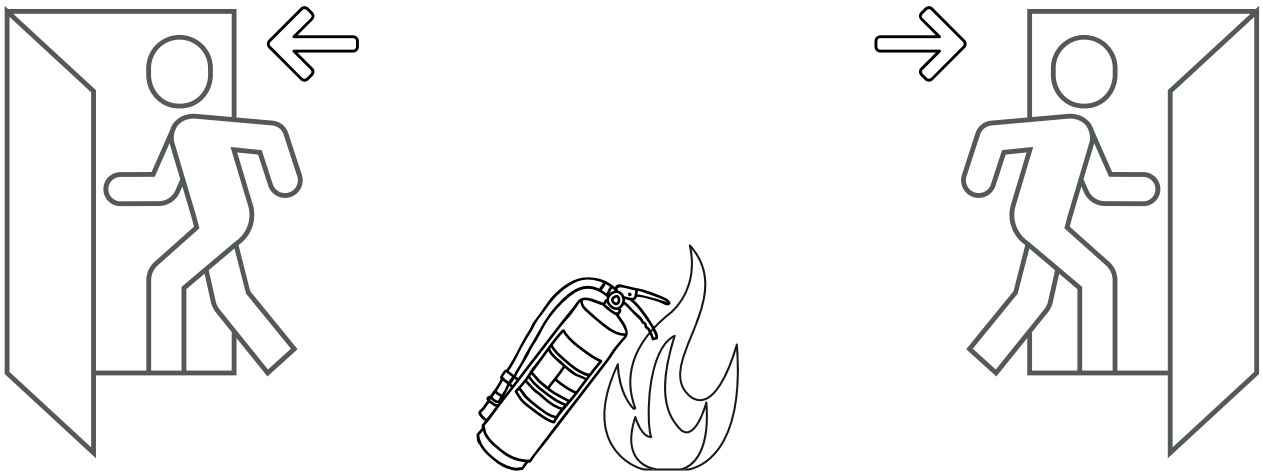

Spune în ce direcție te îndrepți cu autobuzul, în ce direcție este școala și în ce direcție este ieșirea de urgență în caz de incendiu.
Colorează săgețile, conform indicațiilor!

Nume: _____

Colorează cu verde toate săgețile orientate spre dreapta și cu roșu toate săgețile orientate spre stânga!

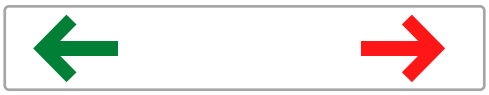

stânga dreapta

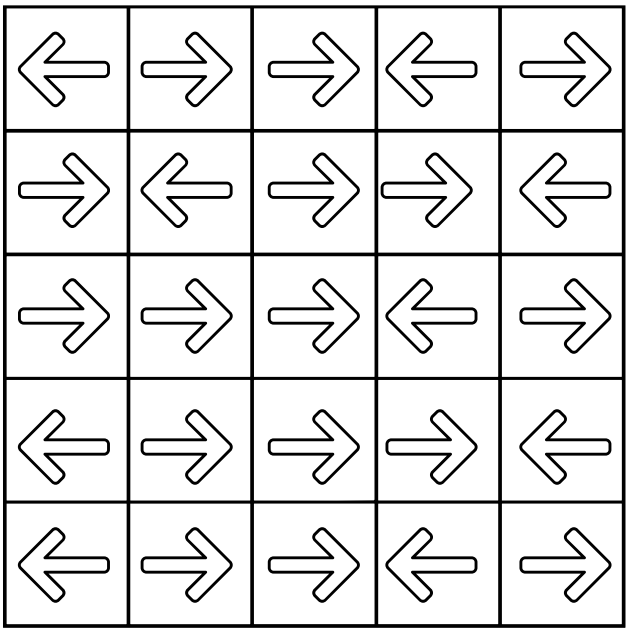

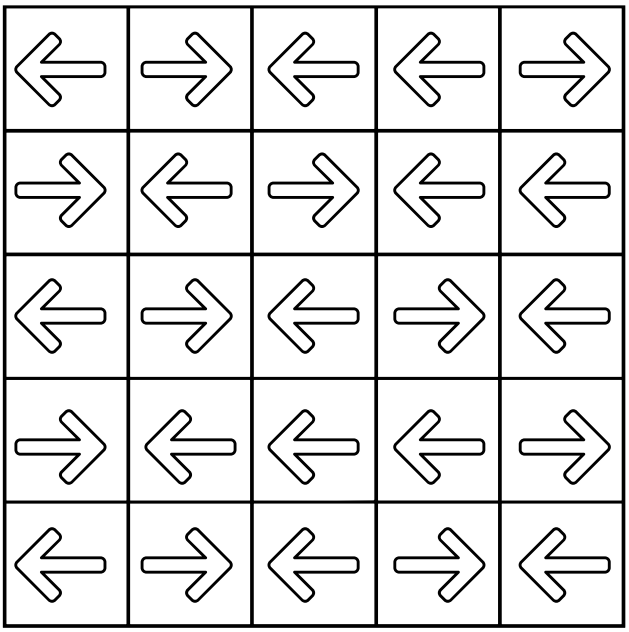

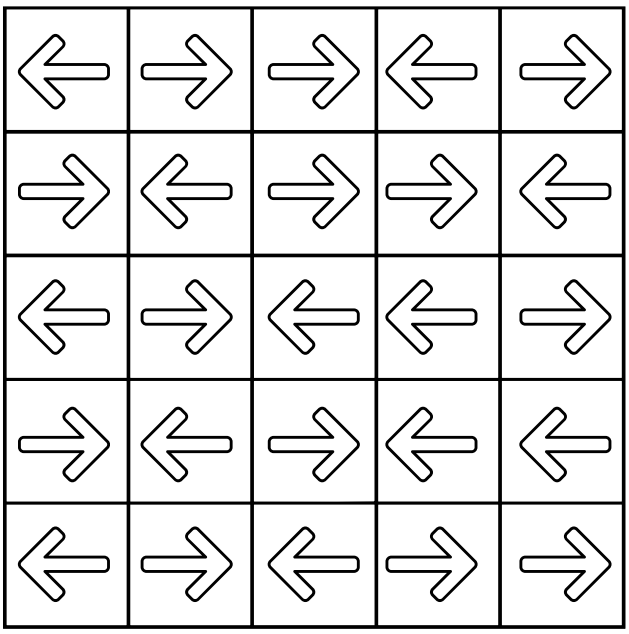

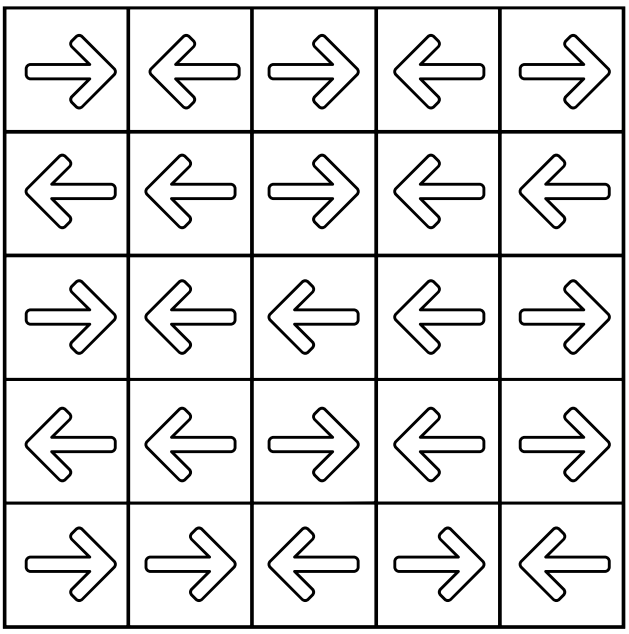